ASSIGNMENT – 13

STD 1 **MATHEMATICS**

CHAPTER 10 **GEOMETRY**

BOOKWORK

1. Do Page no. 129 AND 131 of your Mathematics Textbook.
2. Do Page no. 81 to 84 of your Mathematics Workbook.

COPYWORK

First Page

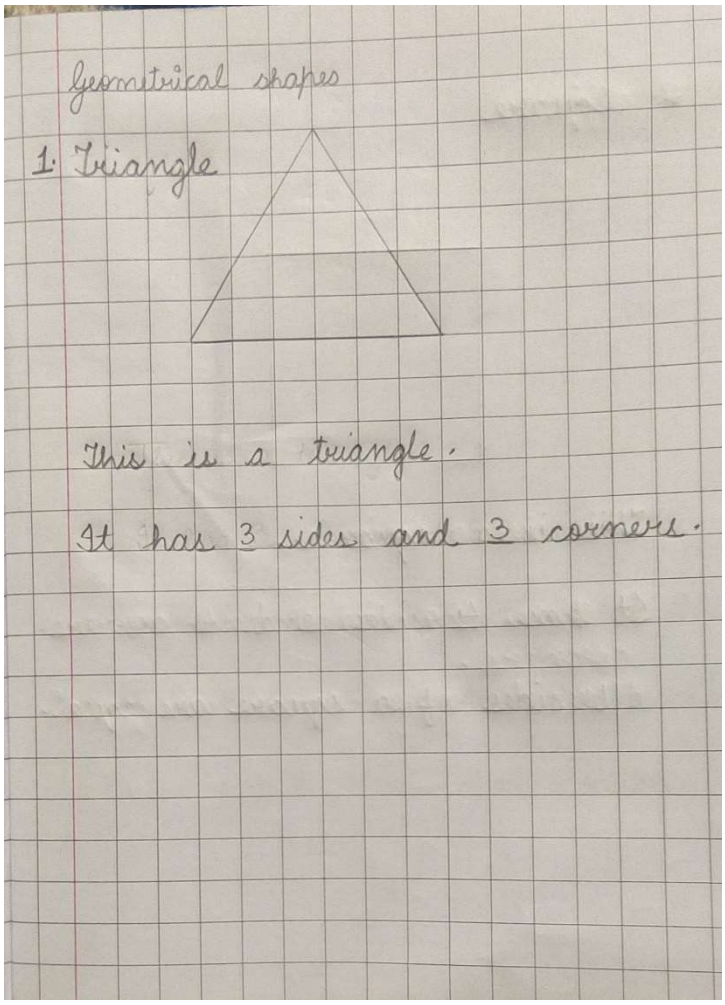

Second Page

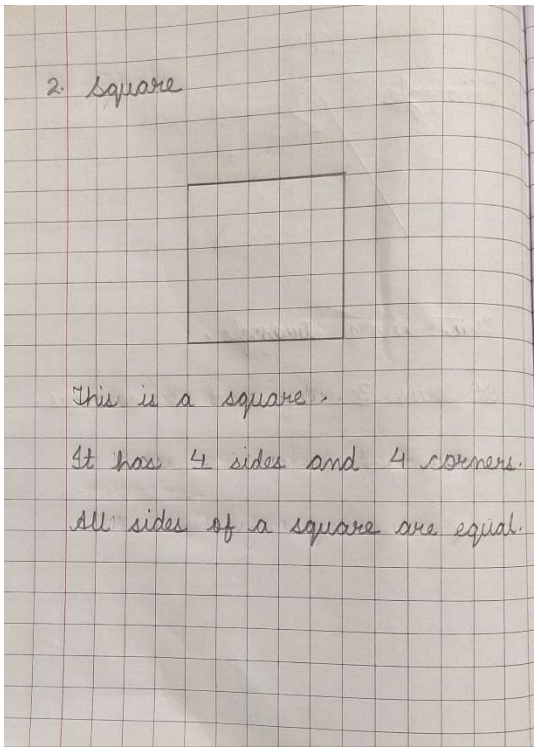

2. Square

This is a square.

It has 4 sides and 4 corners.

All sides of a square are equal.

Third Page

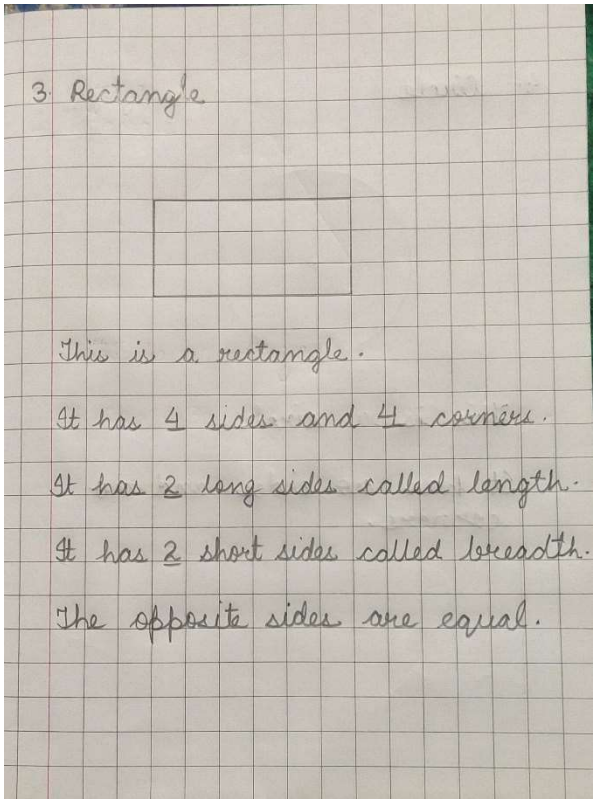

3. Rectangle

This is a rectangle.

It has 4 sides and 4 corners.

It has 2 long sides called length.

It has 2 short sides called breadth.

The opposite sides are equal.

Fourth Page

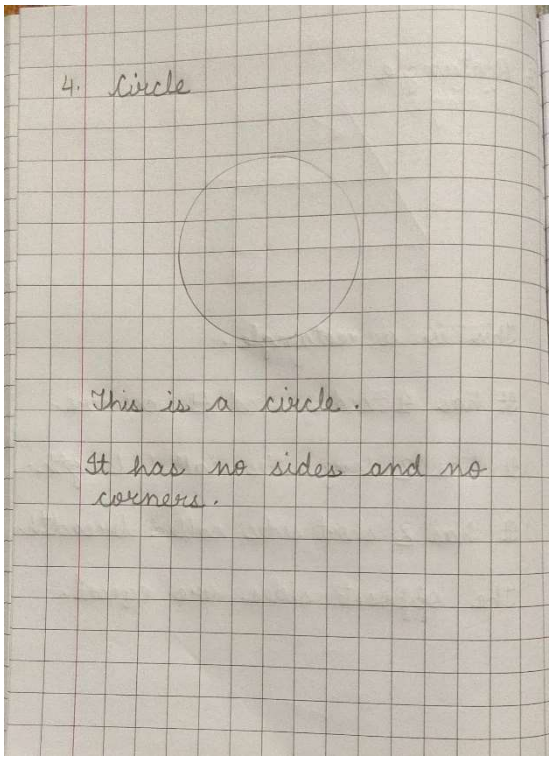

Fifth Page

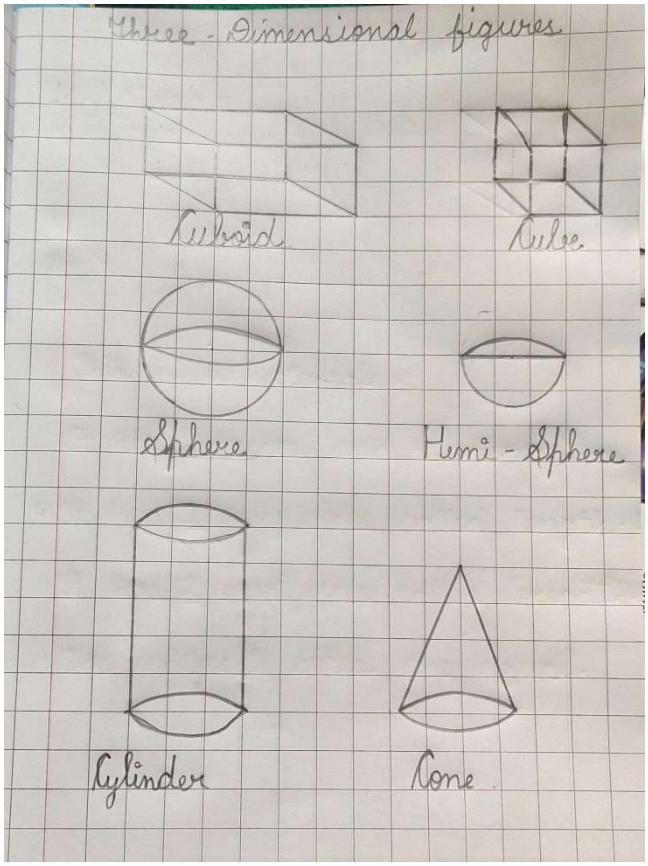